SUNSHINE MATH-2 *Name:*_____

Earth, XVI *(This shows my own thinking.)*

★★★ 1. Tanya has 60¢ in dimes and nickels. She has the same number of dimes as nickels. How many of each does she have?

Answer: _____ dimes and _____ nickels

★ 2. 47 pigs ran a race. 21 of them did not finish the race. How many pigs finished?

Answer: _____ pigs

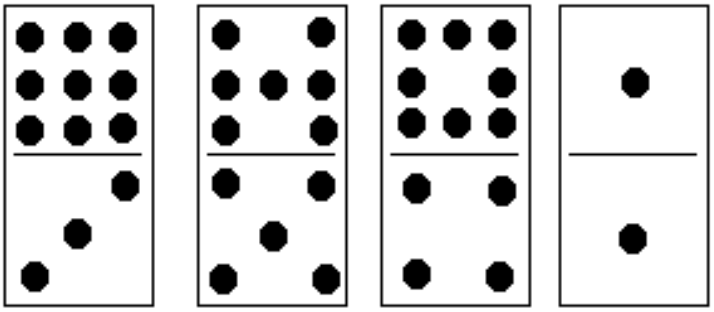

★★ 3. Name the domino that matches all of the clues below:

A B C D

I have 12 dots.
There is an odd number of dots at each end.
I have at least 4 dots on each end.

Answer: _____

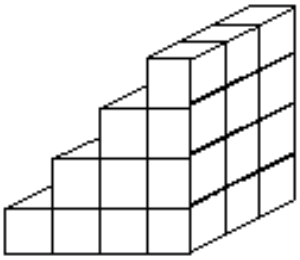

★★ 4. How many cubes does it take to make these steps? Each step is 3 blocks wide.

Answer: _____ cubes

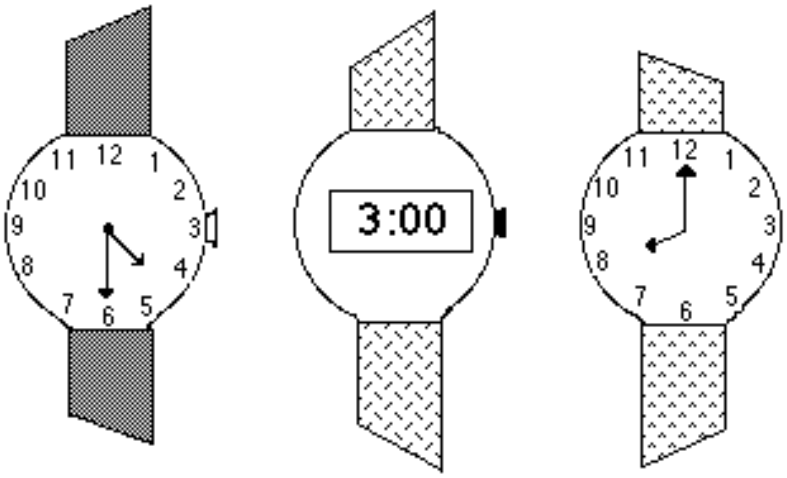

★★★ 5. Sue, George and Rose are learning to tell time. They have brand new watches. Match the letter of the person with their watch.

a. Sue said, " It is time to go home from school."

b. George said, "It is time for school to start."

c. Rose said, "It is 4:30 and time for soccer practice."

Answers: _____ _____ _____

★★★★ 6. Taffy had 3 female puppies. Two years later each puppy had 3 puppies herself. How many grandpuppies did Taffy have? _____