SUNSHINE MATH-1

Venus, XVI

*Name:*_____

(This shows my own thinking.)

★★★ 1. Put 2, 3, 4, 6, 7 and 8 in the circles so that the sum along <u>each</u> line is 19. Use each number just once.

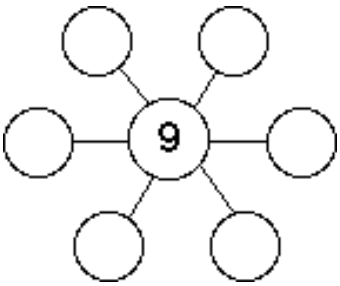

★★★ 2. Use the calendar to answer the questions.

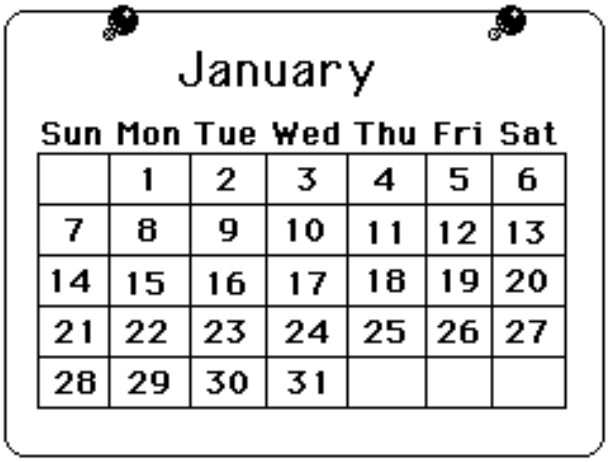

January

Sun	Mon	Tue	Wed	Thu	Fri	Sat
	1	2	3	4	5	6
7	8	9	10	11	12	13
14	15	16	17	18	19	20
21	22	23	24	25	26	27
28	29	30	31			

What date is the second Wednesday of the month?

Answer: _____

How many Saturdays are in January?

Answer: _____

What date is two days before the fourth Thursday?

Answer: _____

★ 3. What numeral do the number blocks show?

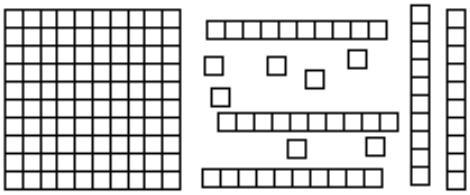

Answer: ____

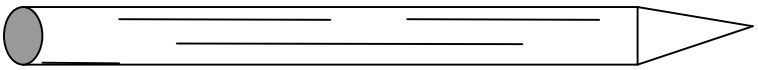

★ 4. Draw a pencil that is 3 centimeters shorter than the one above:

Draw it here:

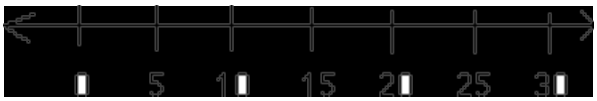

★★ 5. On a number line,

a. is 13 closer to 10 or 20?

Answer: _____

b. is 28 closer to 20 or 30?

Answer: _____

★★★★ 6. Use the picture graph about a class to answer the questions.

Our Favorite Subject	
art	☯ ❀ ❀ ❀
music	☯ ☯ ❀ ❀
reading	☯ ☯ ❀
math	☯ ❀ ❀

key: ☯ = 2 boys
❀ = 2 girls

How many people like art best?

Answer: ____

How many more people like music than reading?

Answer: ____

How many boys and how many girls are in the class?

Answer: ___ boys and ___ girls

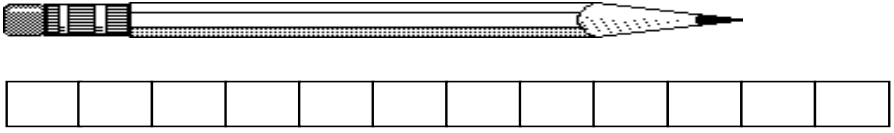

★ 7. How long is the pencil? Each box is 1 centimeter long.

Answer: _____ centimeters